Name : _____

Addition Sentence

Hundredth: S2

Write the addition sentence that describes each model.

1)

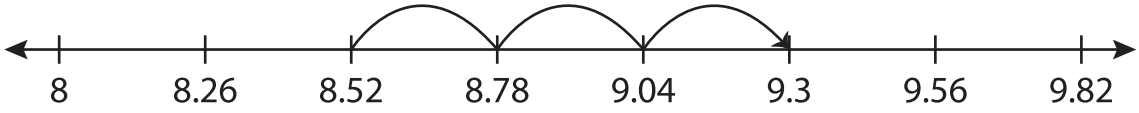

_____ + _____ = _____

2)

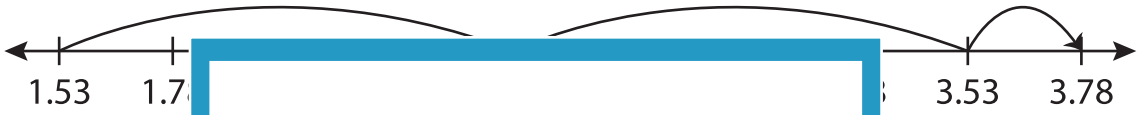

3)

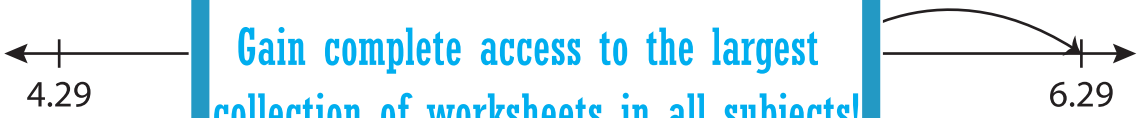

4)

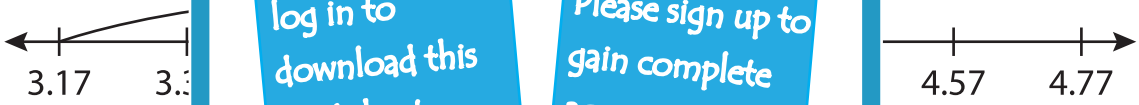

5)

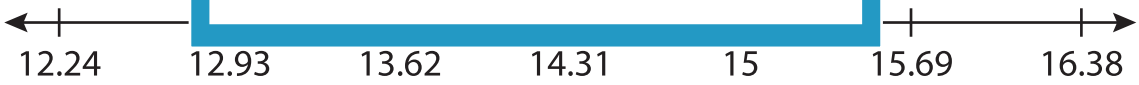

_____ + _____ = _____

6)

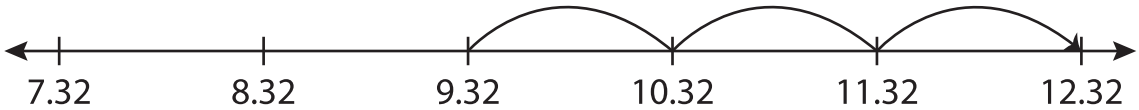

_____ + _____ = _____

PREVIEW

Gain complete access to the largest collection of worksheets in all subjects!

Members, please log in to download this worksheet.

Not a member? Please sign up to gain complete access.

www.mathworksheets4kids.com