Name : _____ Score : _____

Comparing Integers

Sheet 1

A) Circle the greater integer in each fish bowl.

1) 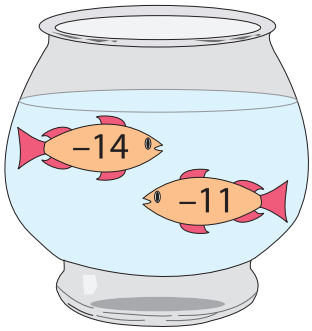

2) 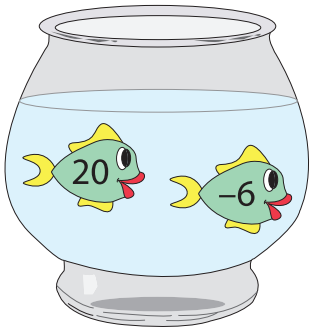

3) 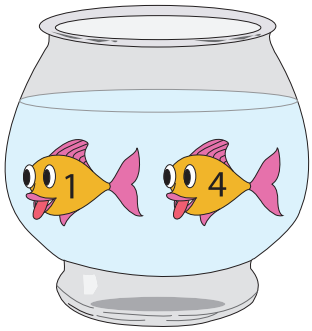

4) 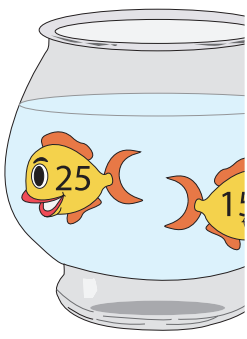

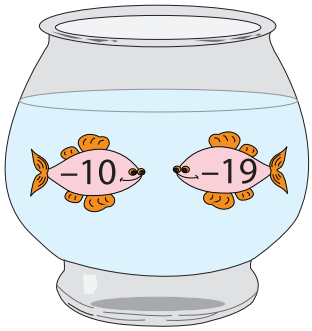

PREVIEW

Gain complete access to the largest collection of worksheets in all subjects!

Members, please log in to download this worksheet.

Not a member? Please sign up to gain complete access.

www.mathworksheets4kids.com

B) Circle the smalle

1) 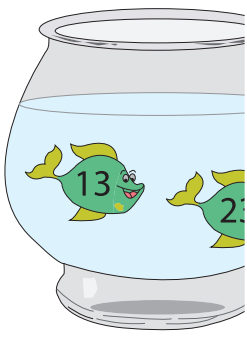

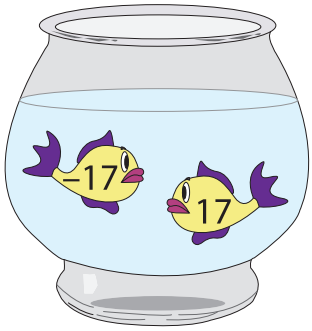

4) 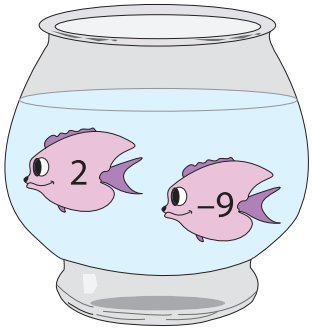

5) 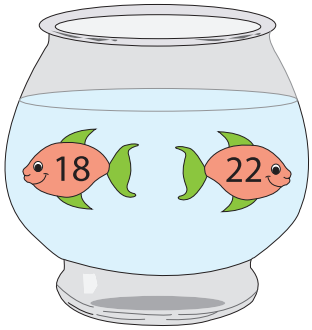

6) 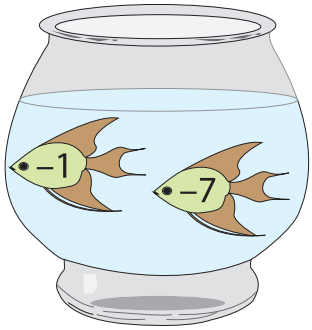