Name : _____

Area – Mixed Shapes

Sheet 2

Find the area of each shape.

1)

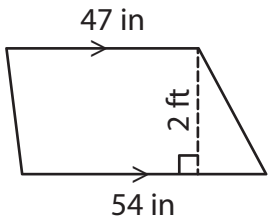

Area = _____ in

2)

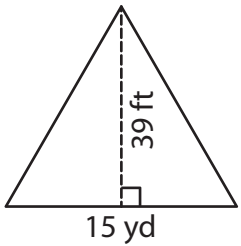

3)

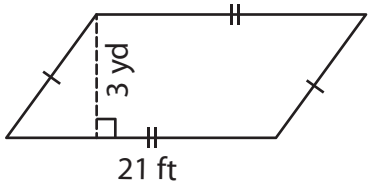

Area = _____ ft^2

4)

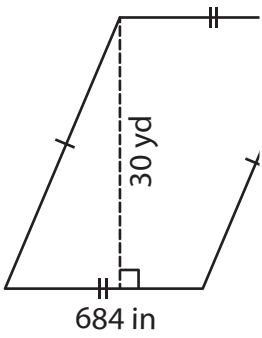

Area = _____ yd

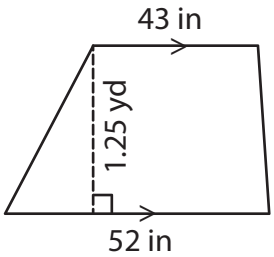

Area = _____ in^2

PREVIEW

Gain complete access to the largest collection of worksheets in all subjects!

Members, please log in to download this worksheet.

Not a member? Please sign up to gain complete access.

www.mathworksheets4kids.com

7) Find the area of the rec feet and11 yards respectively.

_____ square feet

8) The height of a triangle is 18 inches. What is the area of the triangle, if the base is 2 yards?

_____ square yards