Name : _____

ES1

Radius / Diameter

A) Find the radius and diameter of each circle.

1)

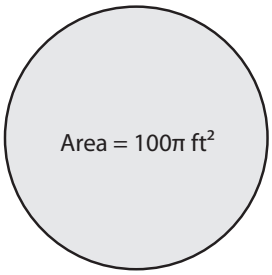

Radius = _____

Diameter = _____

2)

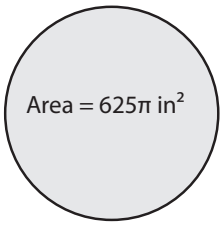

3)

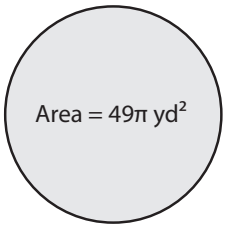

Radius = _____

Diameter = _____

4)

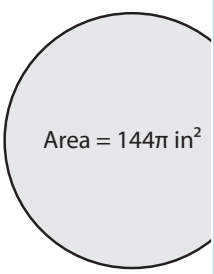

Radius = _____

Diameter = _____

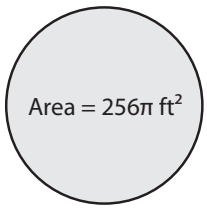

Radius = _____

Diameter = _____

PREVIEW

Gain complete access to the largest collection of worksheets in all subjects!

Members, please log in to download this worksheet.

Not a member? Please sign up to gain complete access.

www.mathworksheets4kids.com

B) Choose the corr

7)

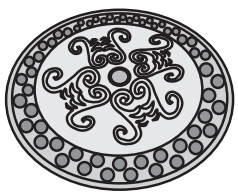

The circular floor carp oor carpet?

a) 22 in b) 44 in c) 88 in

8)

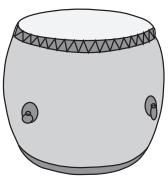

The area of the drumhead is 400π in². Find the diameter of the drumhead.

a) 80 in b) 20 in c) 40 in