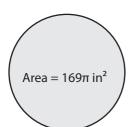
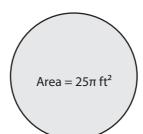
## **Radius / Diameter**

A) Find the radius and diameter of each circle.

1)



2)



3)



Radius = \_\_\_\_\_

Diameter = \_\_\_\_\_

**PREVIEW** 

Radius = \_\_\_\_\_

iameter = \_\_\_\_

4)



Radius =

Diameter = \_\_\_\_\_

Gain complete access to the largest collection of worksheets in all subjects!

Members, please log in to download this worksheet. Not a member?
Please sign up to
gain complete
access.

Area =  $289\pi \text{ in}^2$ 

Radius = \_\_\_\_\_ )iameter =

B) Choose the corr

7) If the dartboard has a

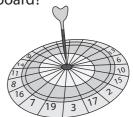
a) 104 in

b) 52 in

c) 26 in

www.mathworksheets4kids.com





8) The area of the coin is  $361\pi$  in<sup>2</sup>. Find the radius of the coin.

a) 19 in

b) 76 in

c) 38 in

