Name : _____

Circle - Area

Radius/Diameter: ES2

Find the area of each circle in terms of π.

1)

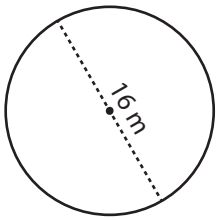

Area = _____

2)

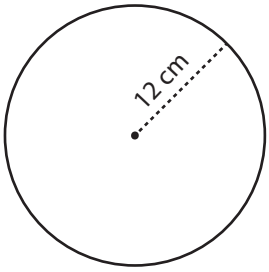

3)

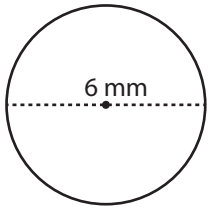

rea = _____

4)

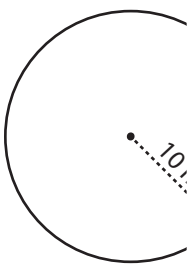

Area = _____

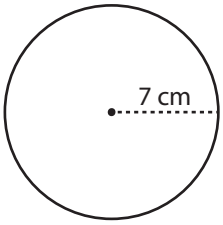

rea = _____

PREVIEW

Gain complete access to the largest collection of worksheets in all subjects!

Members, please log in to download this worksheet.

Not a member? Please sign up to gain complete access.

www.mathworksheets4kids.com

7) If the

a) 4π c

8) What

a) 676π mm² b) 52π mm² c) 26π mm² d) 169π mm²

9)

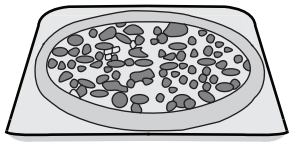

The diameter of the pizza is 45 cm. What is the maximum area available for toppings? Write your answer in terms of π.

Area = _____