Name : _____

# Enlarge / Reduce

Shapes: S1

1)

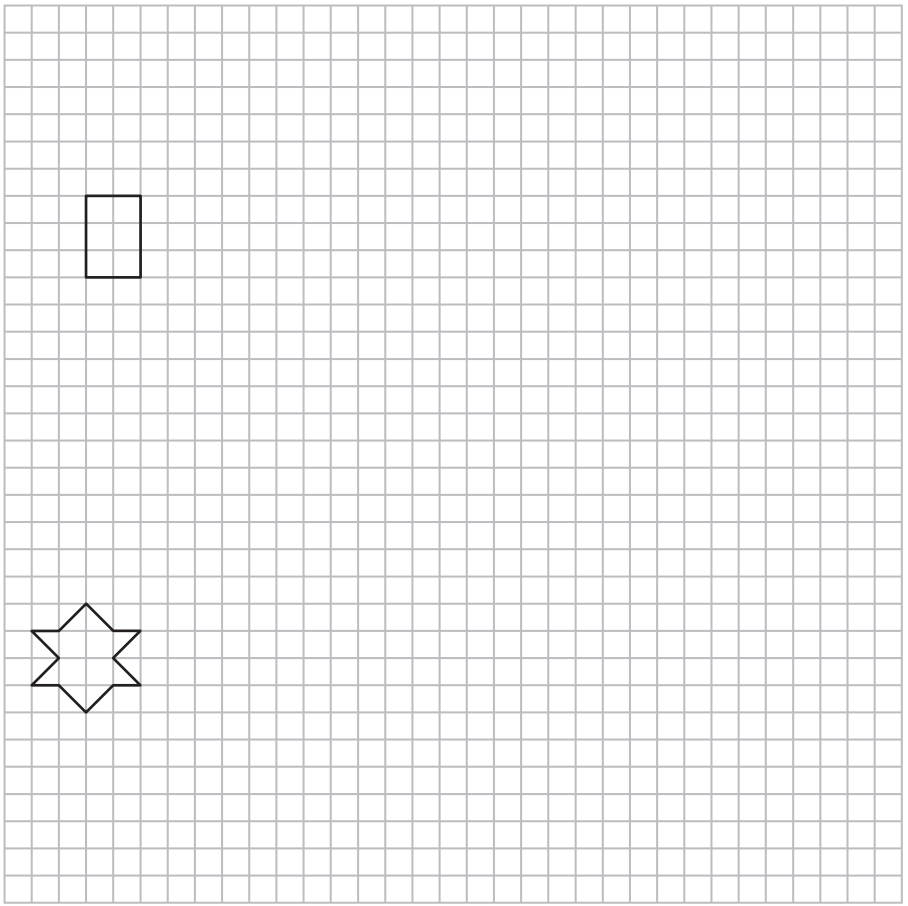

Enlarge the shapes using the scale factor 1 : 2.

2)

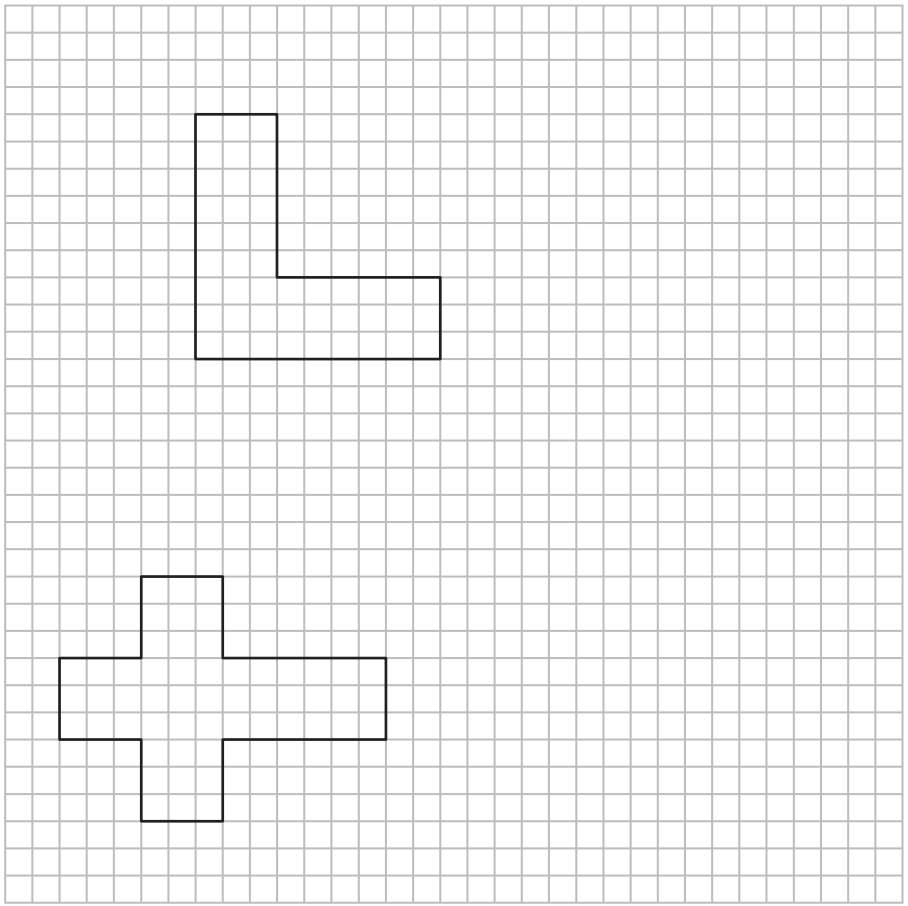

Reduce the shapes using the scale factor 3 : 1.

Name : _____

**Answer key**

# Enlarge / Reduce

Shapes: S1

1)

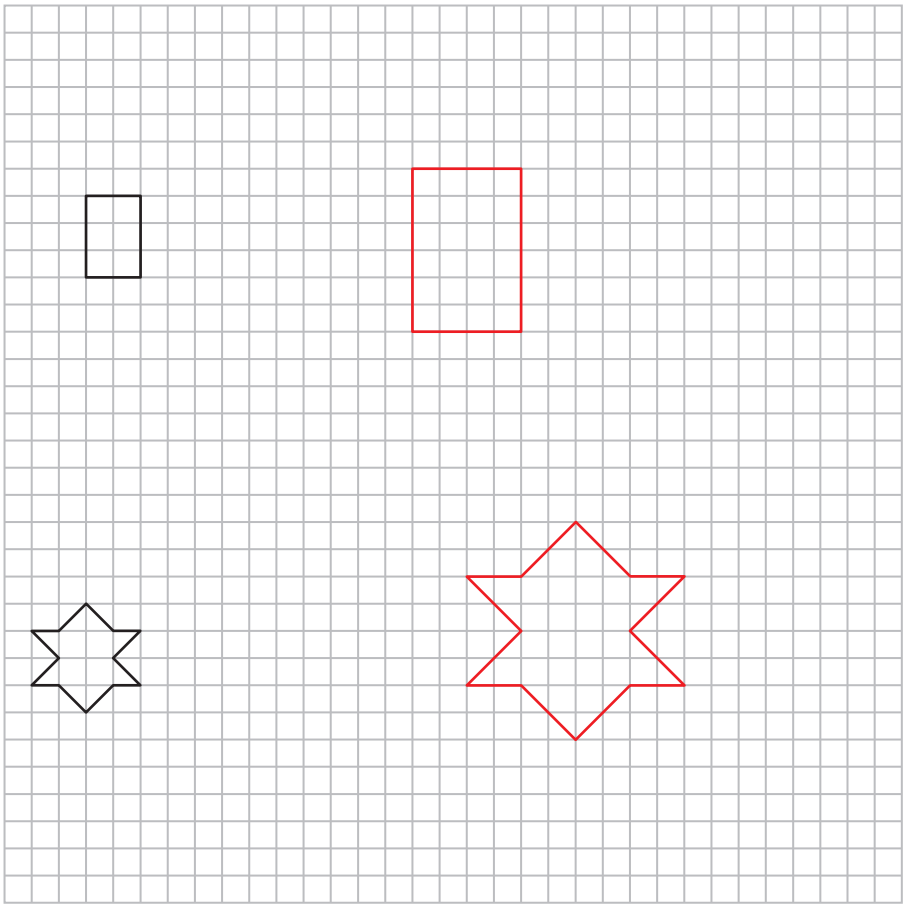

Enlarge the shapes using the scale factor 1 : 2.

2)

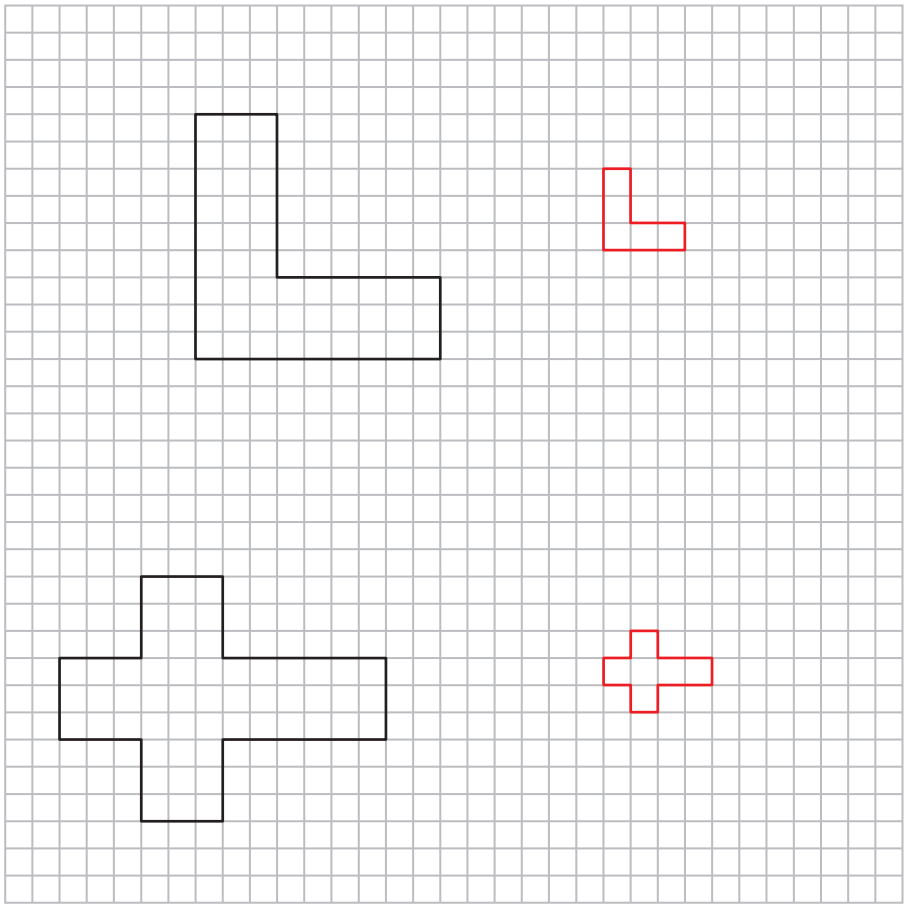

Reduce the shapes using the scale factor 3 : 1.