Name : _____

Surface Area - Rectangular Prism

Decimals: S1

Find the surface area of each rectangular prism.

1)

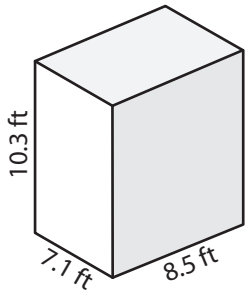

Surface Area = _____

2)

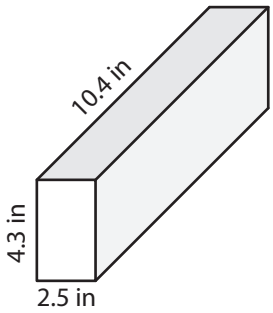

Surface Area = _____

3)

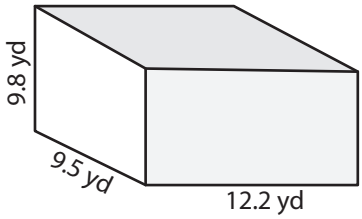

Surface Area = _____

4)

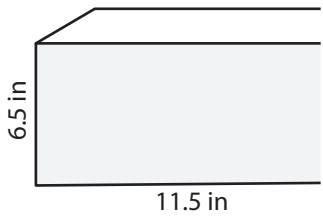

Surface Area = _____

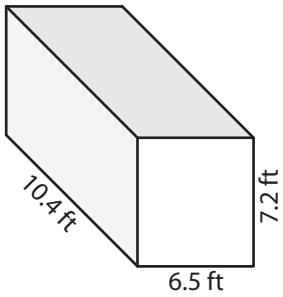

ace Area = _____

7)

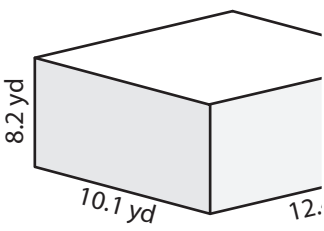

Surface Area = _____

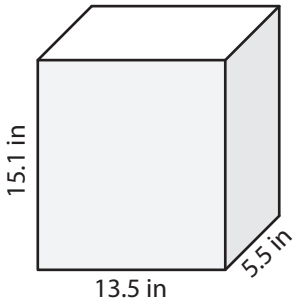

Surface Area = _____

PREVIEW

Gain complete access to the largest collection of worksheets in all subjects!

Members, please log in to download this worksheet.

Not a member? Please sign up to gain complete access.

www.mathworksheets4kids.com

10) The length, width, and height of a wooden box are 12.3 inches, 6.4 inches, and 7.5 inches respectively. Find the surface area of the box.

Surface Area = _____