Name : _____

Multi-Step Equations: Shapes

Type 1: S1

Find the unknown value given in each shape.

1)

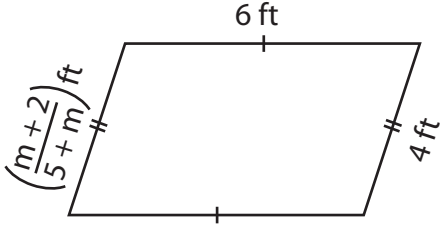

m = _____

2)

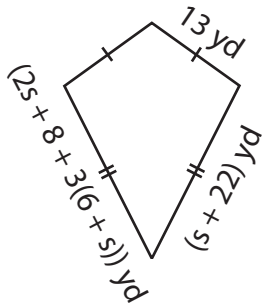

3)

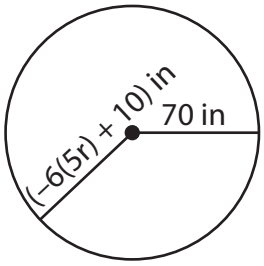

r = _____

PREVIEW

Gain complete access to the largest collection of worksheets in all subjects!

Members, please log in to download this worksheet.

Not a member? Please sign up to gain complete access.

www.mathworksheets4kids.com

4)

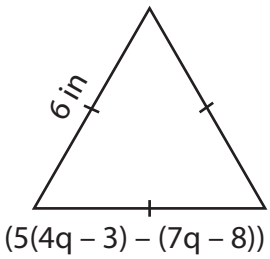

q = _____

6)

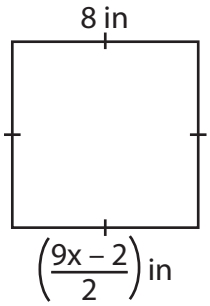

x = _____

7)

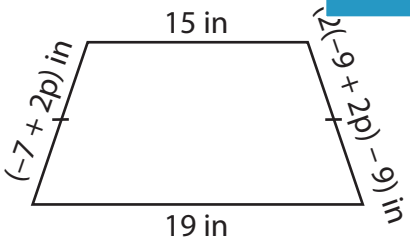

p = _____

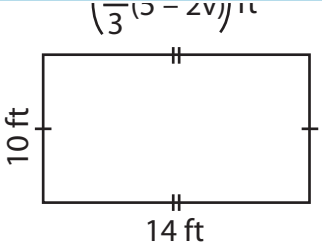

v = _____

9)

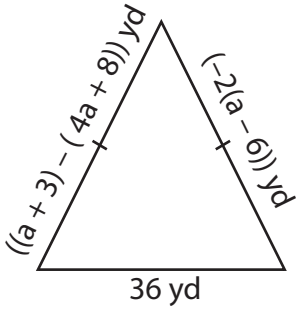

a = _____