Name : _____ Score : _____

Counting Units

Sheet 3

Write the number formed by base ten blocks

1)

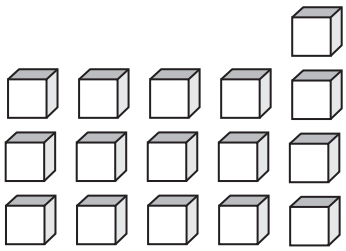

_____

2)

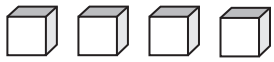

_____

3)

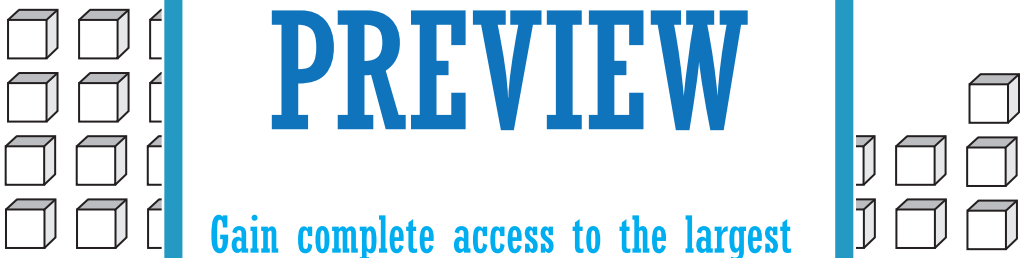

_____

5)

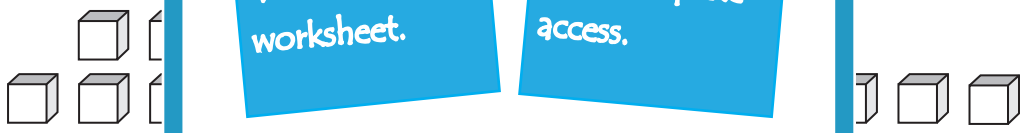

_____

7)

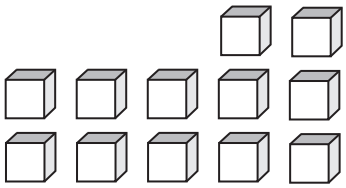

_____

8)

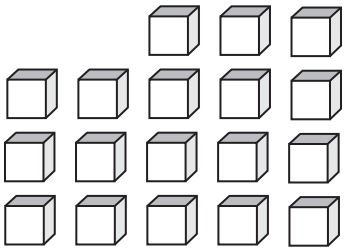

_____

PREVIEW

Gain complete access to the largest collection of worksheets in all subjects!

Members, please log in to download this worksheet.

Not a member? Please sign up to gain complete access.

www.mathworksheets4kids.com

Name : _____ Score : _____

Answer key

Counting Units

Sheet 3

Write the number formed by base ten blocks

1)

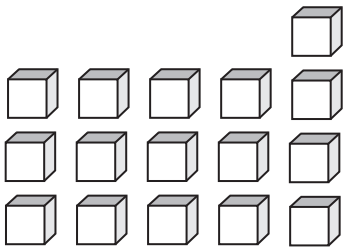

16

2)

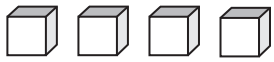

4

3)

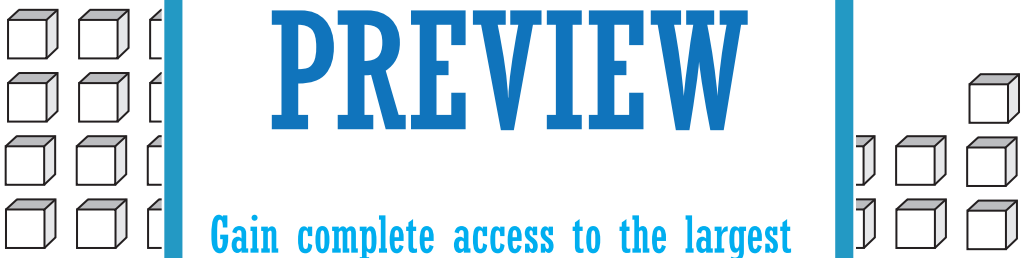

5)

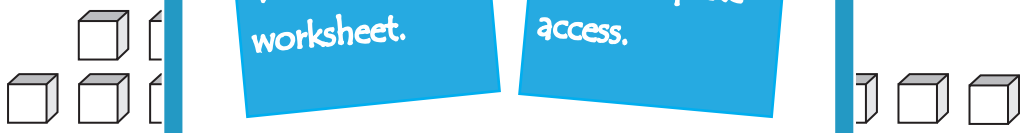

7)

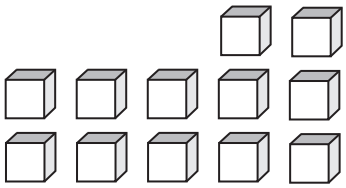

12

8)

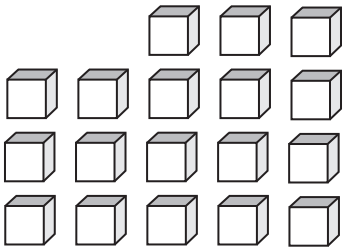

18

PREVIEW

Gain complete access to the largest collection of worksheets in all subjects!

Members, please log in to download this worksheet.

Not a member? Please sign up to gain complete access.

www.mathworksheets4kids.com