Name : _____ Score : _____

Counting Units

Sheet 5

Write the number formed by base ten blocks

1)

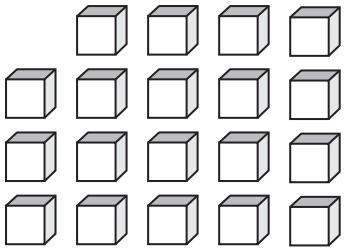

_____

2)

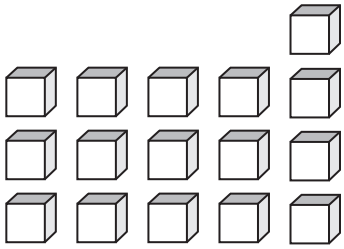

_____

3)

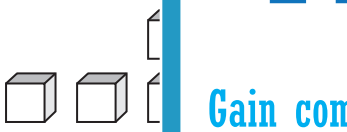

_____

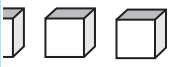

_____

5)

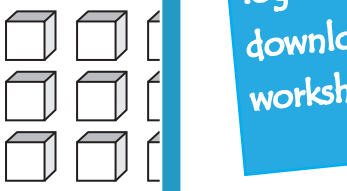

_____

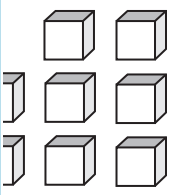

_____

7)

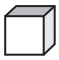

_____

8)

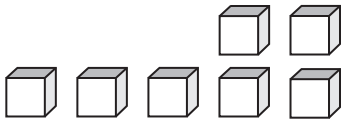

_____

PREVIEW

Gain complete access to the largest collection of worksheets in all subjects!

Members, please log in to download this worksheet.

Not a member? Please sign up to gain complete access.

www.mathworksheets4kids.com

Name : _____ Score : _____

Answer key

Counting Units

Sheet 5

Write the number formed by base ten blocks

1) 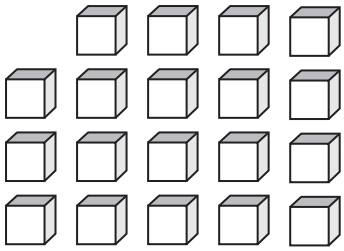

19

2) 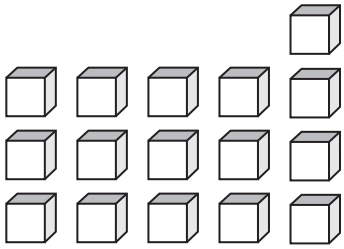

16

3) 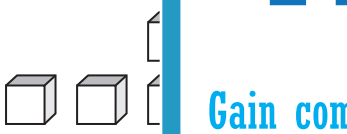

5) 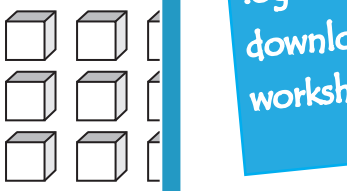

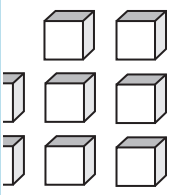

2

7) 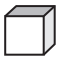

1

8) 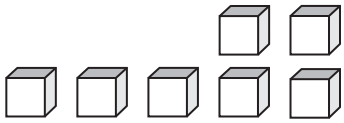

7

PREVIEW

Gain complete access to the largest collection of worksheets in all subjects!

Members, please log in to download this worksheet.

Not a member? Please sign up to gain complete access.

www.mathworksheets4kids.com