Name : _____

Sheet 3

Drawing & Interpreting a Bar Graph

Use the information given in the table to draw a bar graph, and answer the questions.

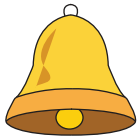	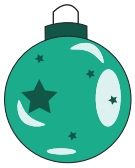	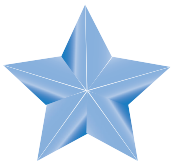
5	**3**	**8**

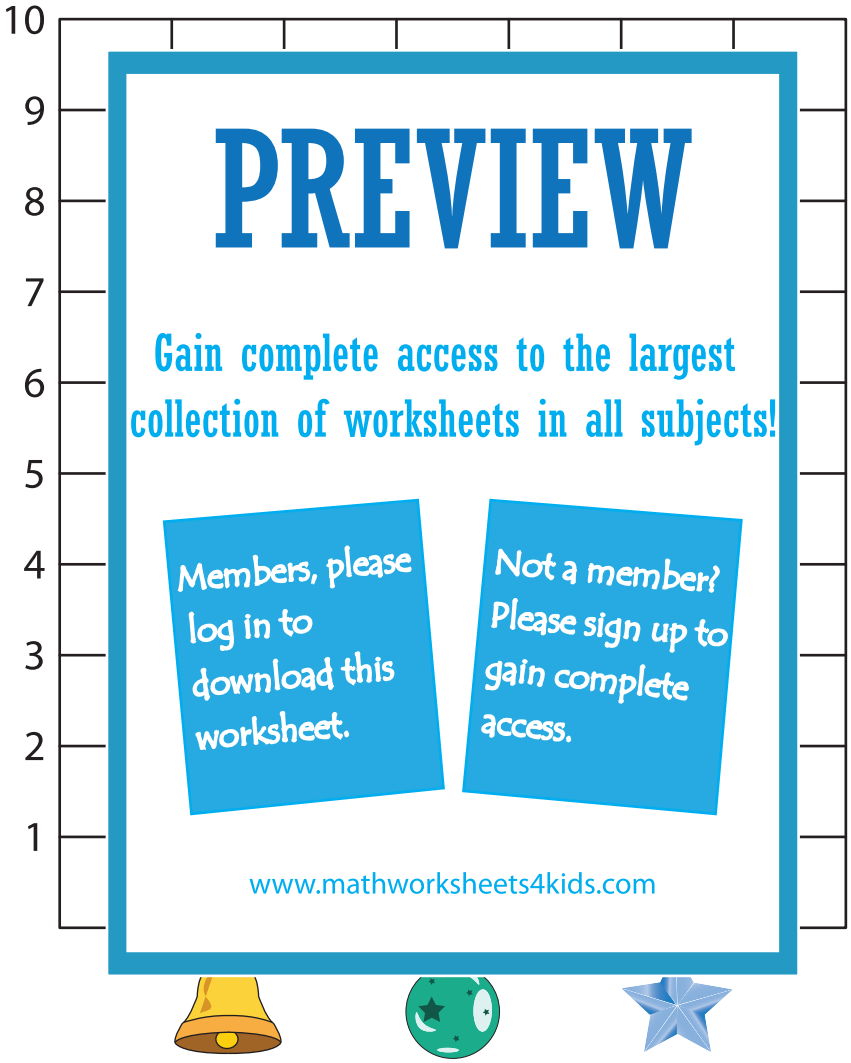

1) How many fewer 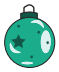 are there than 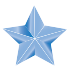 ? _____

2) How many items are there in all? _____

3) How many more 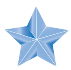 are there than 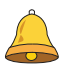 ? _____