Name : _____

Bar Graph - Musical Instruments

Sheet 1

Happy Rhythms Music Store tracks the sales of their musical instruments and records the following data. Draw a bar graph to represent the data and answer the questions

Guitars	Trumpets	Drums	Saxophones	Pianos
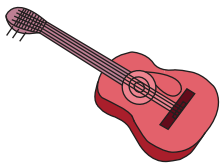	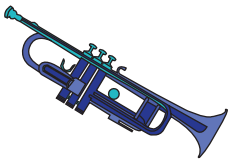	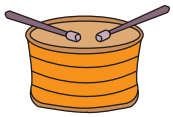	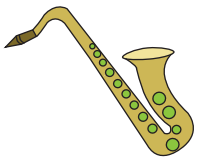	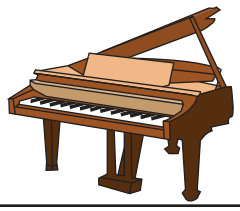
630	720	405	540	405

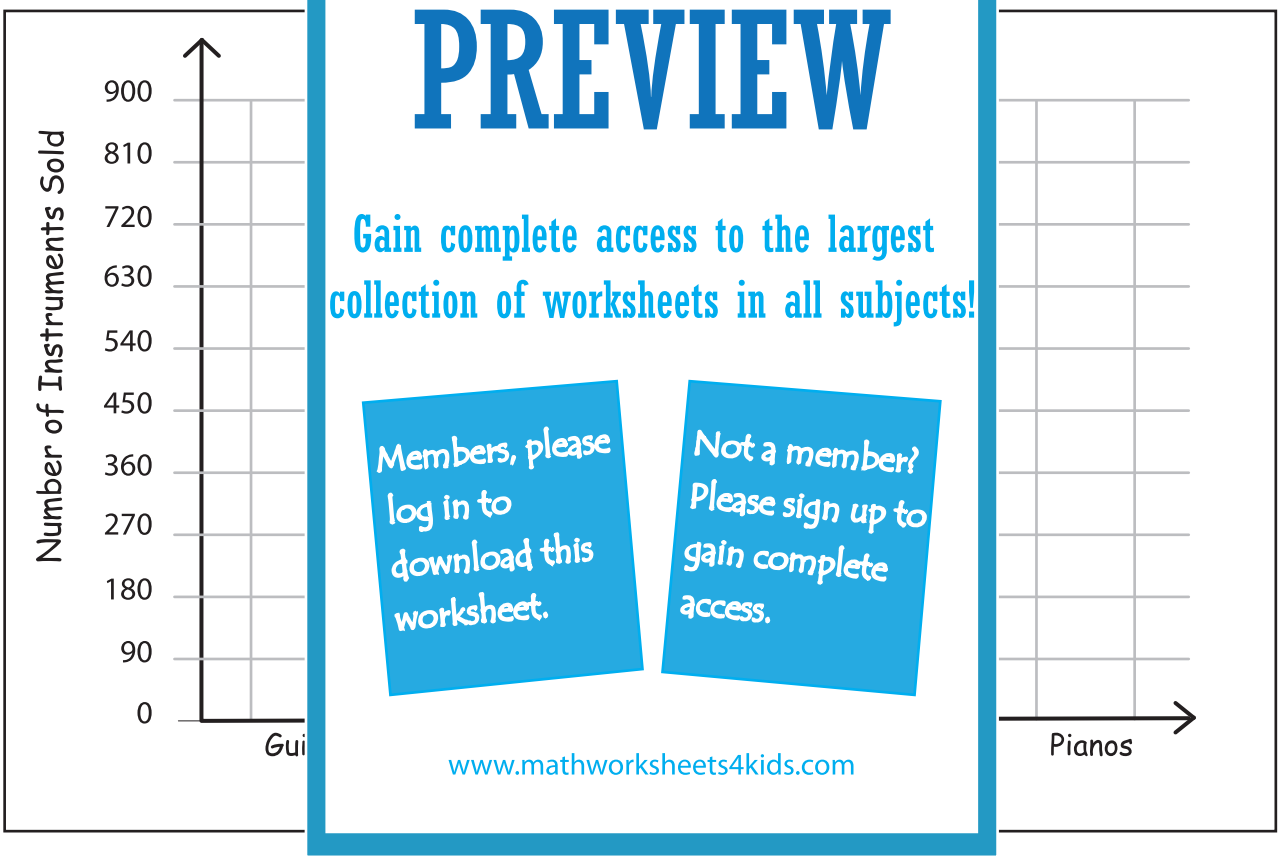

PREVIEW

Gain complete access to the largest collection of worksheets in all subjects!

Members, please log in to download this worksheet.

Not a member? Please sign up to gain complete access.

www.mathworksheets4kids.com

1) How many more guitars than drums are sold? _____

2) Which two instruments have had an equal number of sales? _____

3) What is the difference between the numbers of the trumpet and saxophone? _____

4) How many instruments are sold in all? _____