Name : _____

Percent - Shaded Region

Sheet 1

Calculate the percentage of the shaded region for each figure.

1)

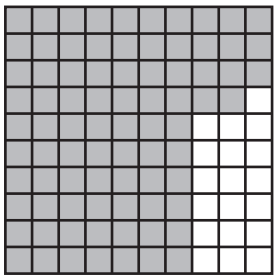

_____

2)

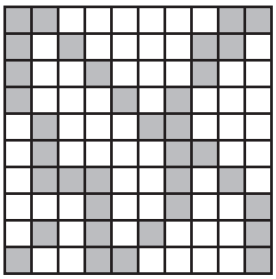

_____

3)

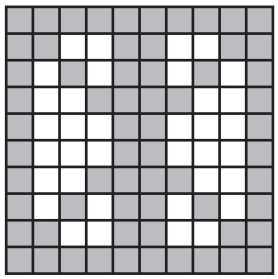

_____

4)

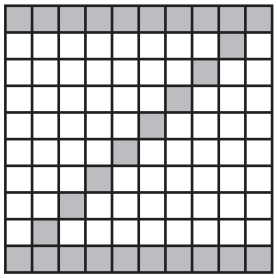

_____

5)

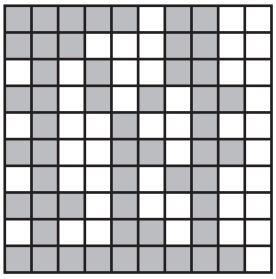

_____

6)

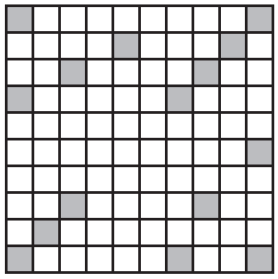

_____

7)

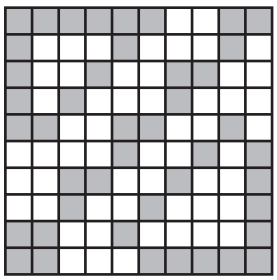

_____

8)

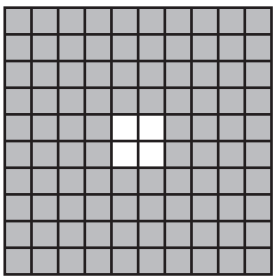

_____

9)

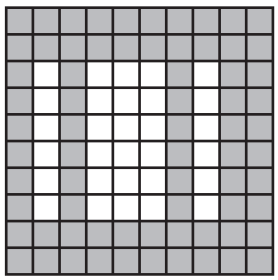

_____