Name : _____

Ordering Temperatures

Warmest to Coldest: S2

Read the thermometers and arrange the temperatures from the warmest to the coldest.

1)

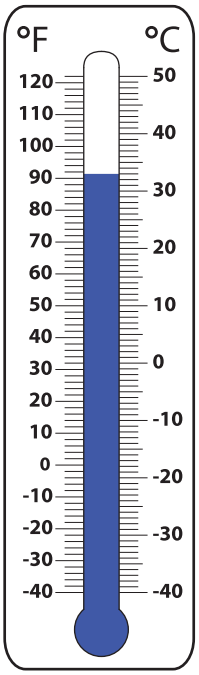

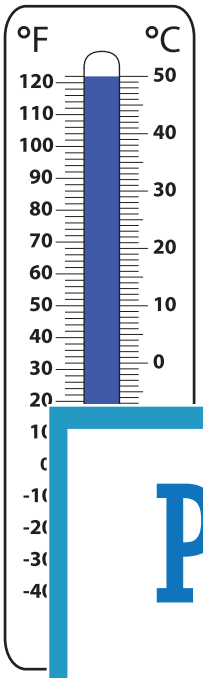

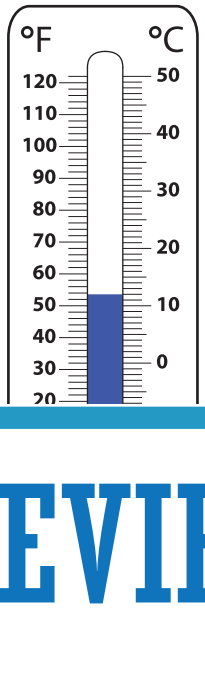

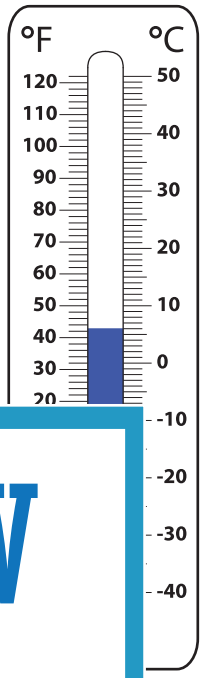

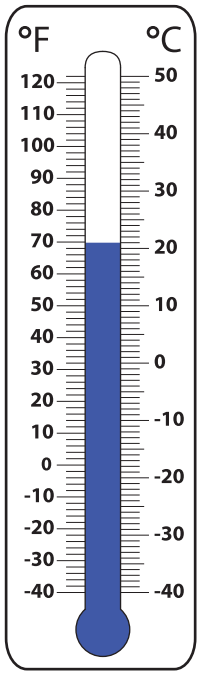

_____ °C _____ °C _____ °C

2)

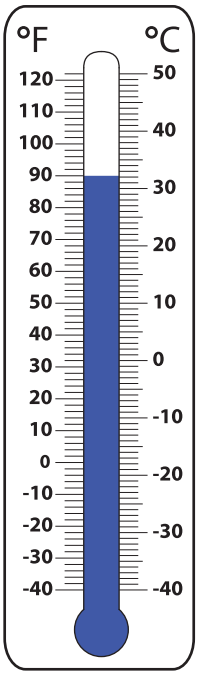

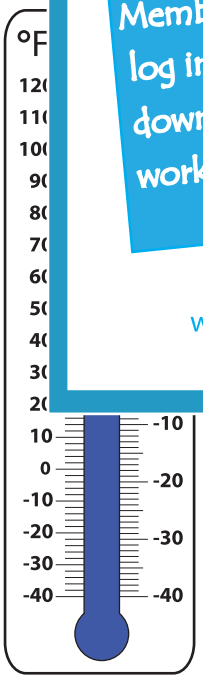

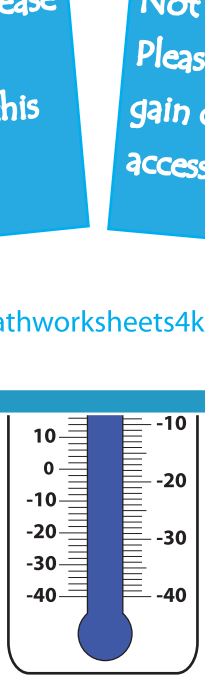

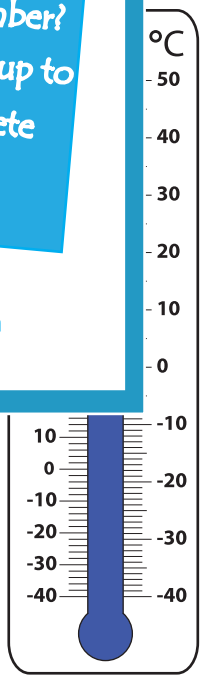

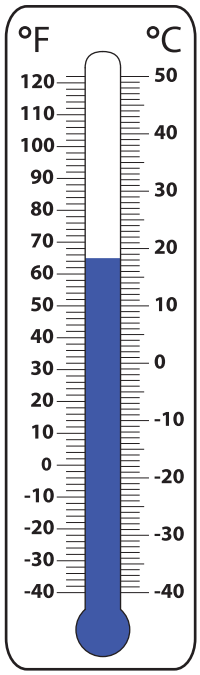

_____ °F _____ °F _____ °F _____ °F _____ °F

PREVIEW

Gain complete access to the largest collection of worksheets in all subjects!

Members, please log in to download this worksheet.

Not a member? Please sign up to gain complete access.

www.mathworksheets4kids.com