Name : _____ Score : _____

DS3

Measuring Weight - Customary Units

Measure the weight of each object.

1)

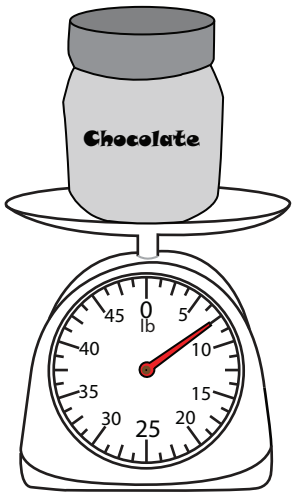

_____

2)

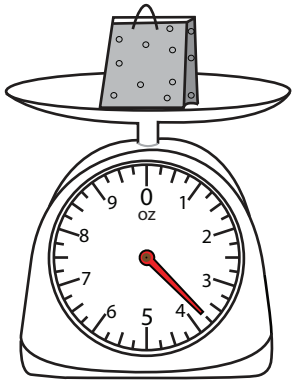

3)

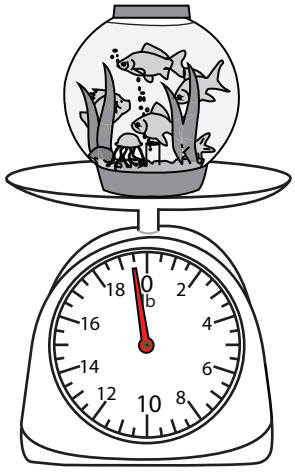

_____ lb

4)

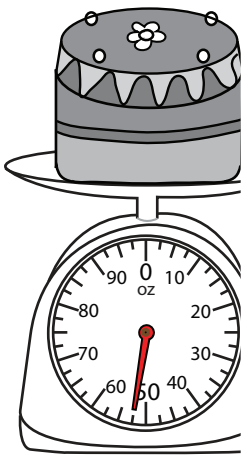

_____ o

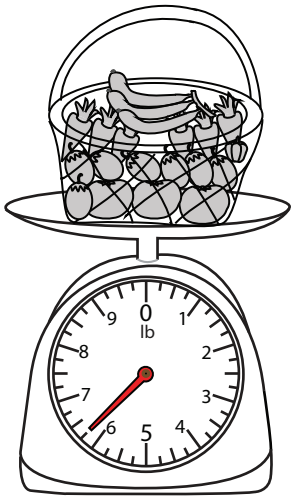

_____ lb

PREVIEW

Gain complete access to the largest collection of worksheets in all subjects!

Members, please log in to download this worksheet.

Not a member? Please sign up to gain complete access.

www.mathworksheets4kids.com

7)

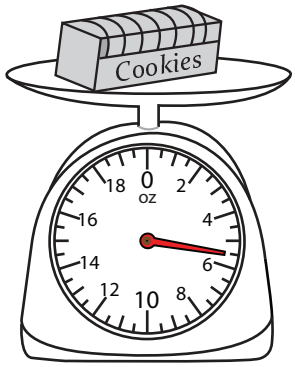

_____ oz

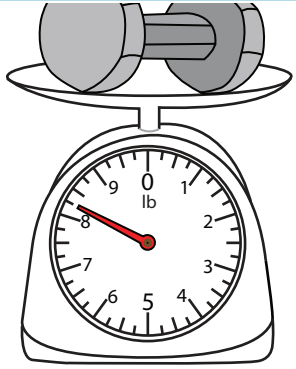

_____ lb

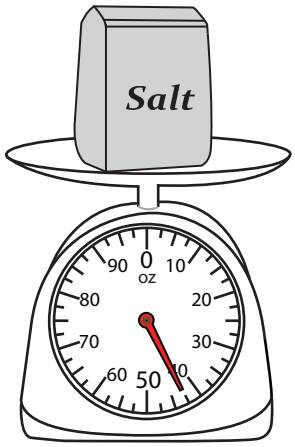

_____ oz

Name : _____ **Answer key** Score : _____

DS3

Measuring Weight - Customary Units

Measure the weight of each object.

1)

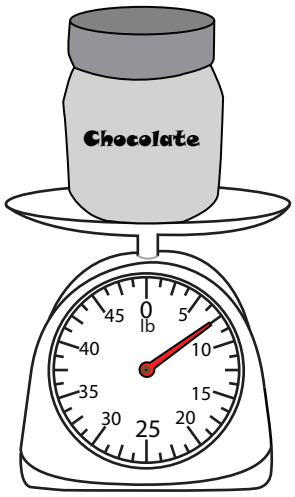

$7\frac{1}{2}$

2)

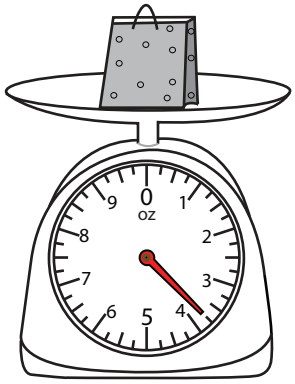

3)

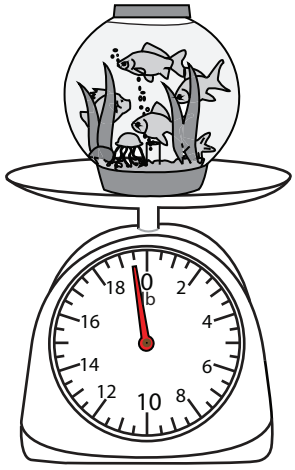

$19\frac{1}{2}$ lb

4)

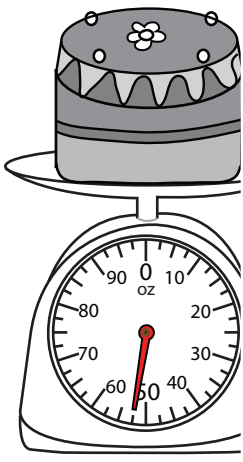

$52\frac{1}{2}$ o

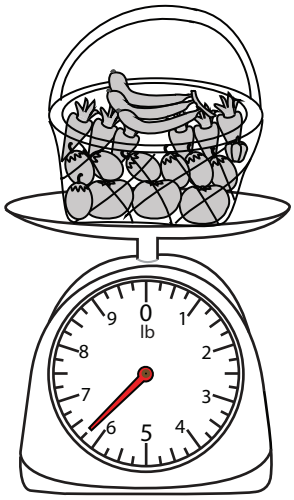

$6\frac{1}{4}$ lb

PREVIEW

Gain complete access to the largest collection of worksheets in all subjects!

Members, please log in to download this worksheet.

Not a member? Please sign up to gain complete access.

www.mathworksheets4kids.com

7)

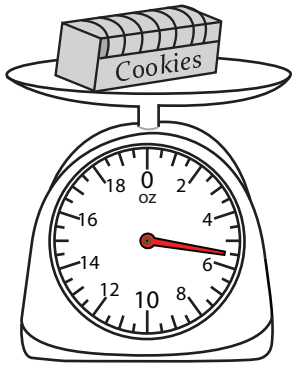

$5\frac{1}{2}$ oz

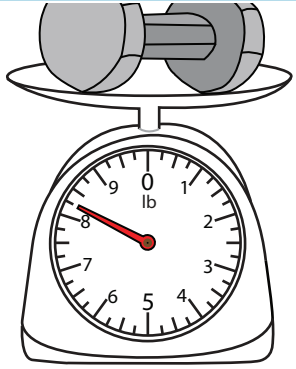

$8\frac{1}{4}$ lb

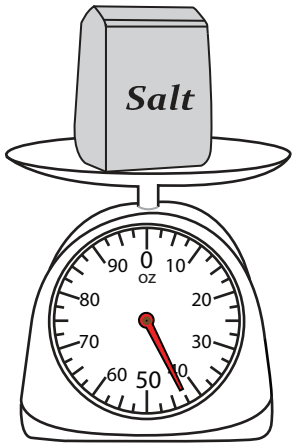

$42\frac{1}{2}$ oz