Name : _____ Score : _____

ES3

# Measuring Weight - Metric Units

Measure the weight of each object.

1)

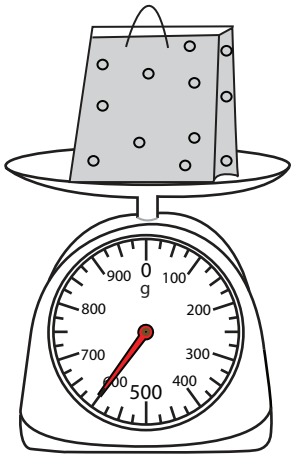


_____

2)

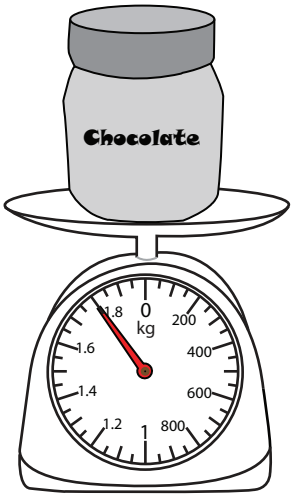


3)

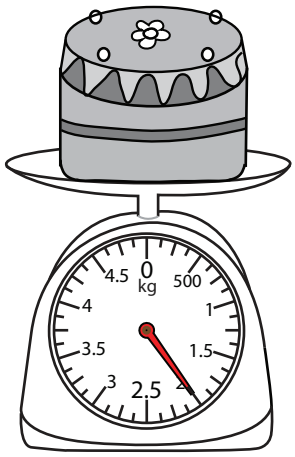


_____ kg

4)

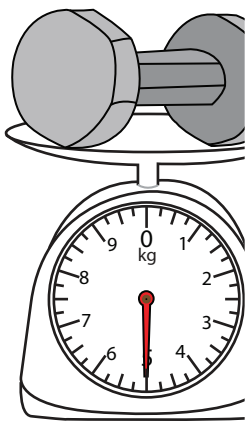


_____

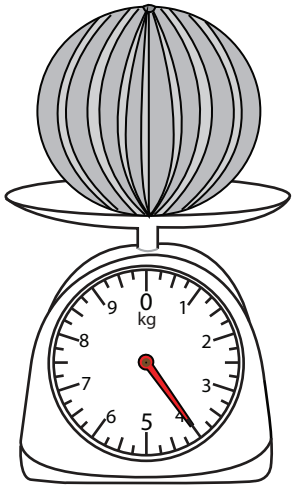


_____ kg

7)

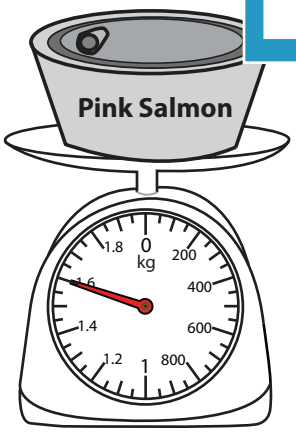


_____ kg

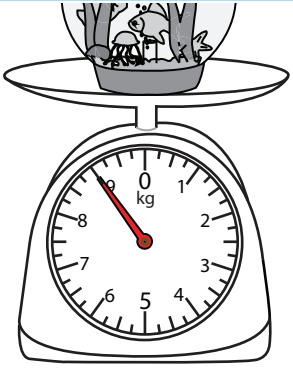


_____ kg

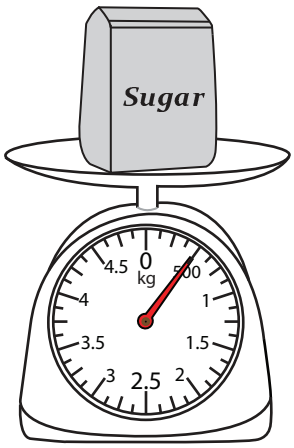


_____ g

PREVIEW

Gain complete access to the largest collection of worksheets in all subjects!

Members, please log in to download this worksheet.

Not a member? Please sign up to gain complete access.

www.mathworksheets4kids.com

Name : _____ **Answer key** Score : _____

ES3

# Measuring Weight - Metric Units

Measure the weight of each object.

1)

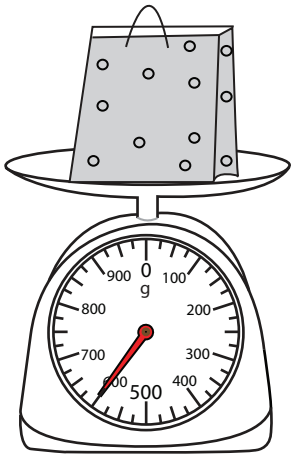


600

2)

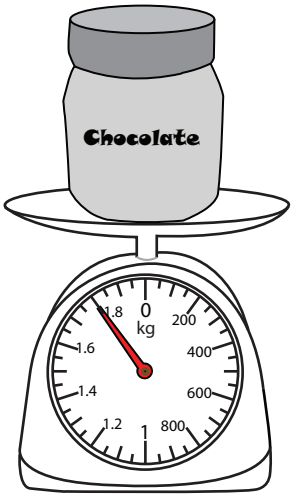


3)

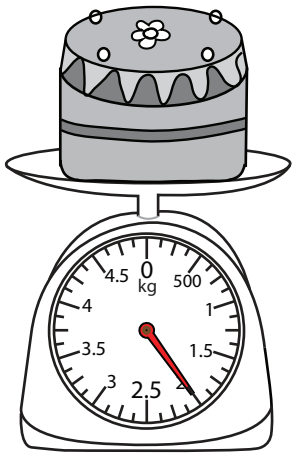


2 kg

4)

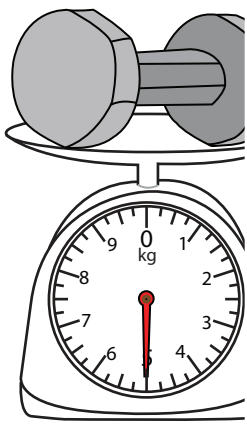


5

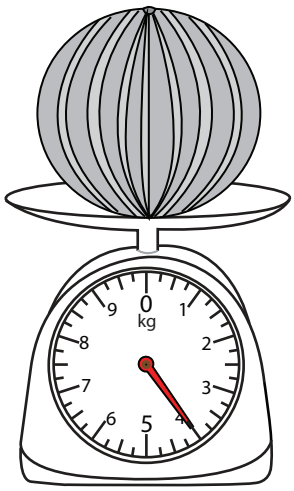


4 kg


PREVIEW

Gain complete access to the largest collection of worksheets in all subjects!

Members, please log in to download this worksheet.

Not a member? Please sign up to gain complete access.

www.mathworksheets4kids.com


7)

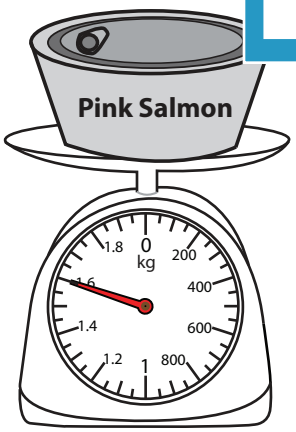


1.6 kg

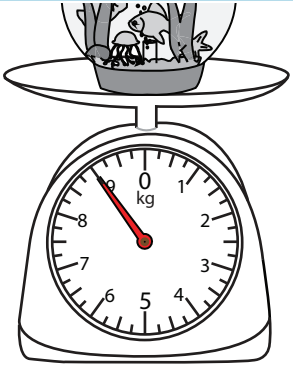


9 kg

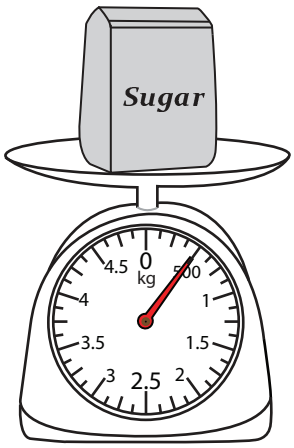


500 g