Name : _____ Score : _____

Base Ten Blocks

Sheet 3

1) 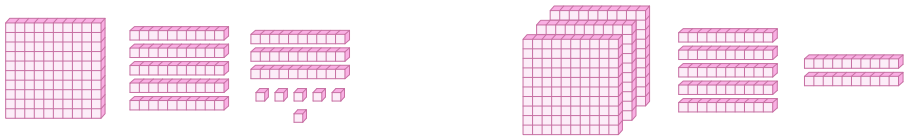

+ =

2) 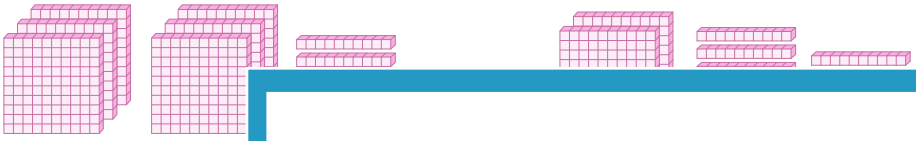

=

3) 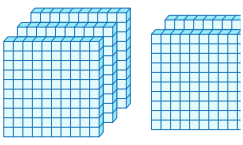

=

4) 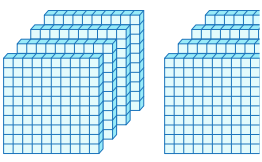

=

5) 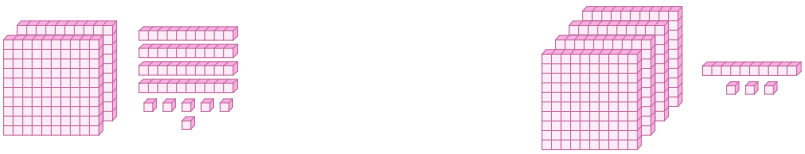

+ =

PREVIEW

Gain complete access to the largest collection of worksheets in all subjects!

Members, please log in to download this worksheet.

Not a member? Please sign up to gain complete access.

www.mathworksheets4kids.com